Name _____ Class _____ Date _____

Practice 12-6

Tessellations

Describe the symmetries of each tessellation. Copy a portion of the tessellation, and draw any centers of rotational symmetry or lines of symmetry.

1. 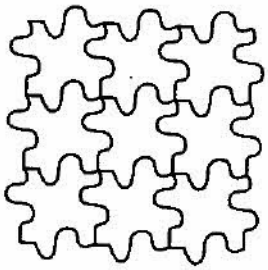

2. 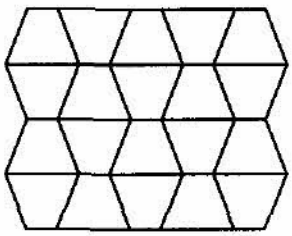

3. 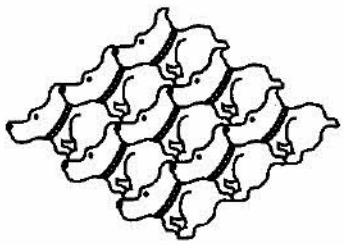

4. 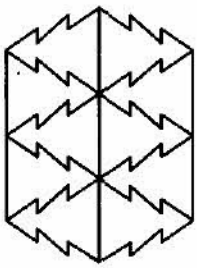

5. 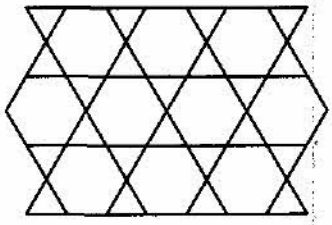

6. 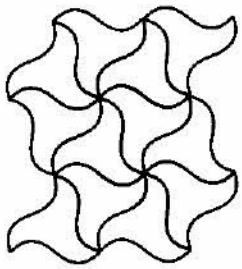

Identify the repeating figure or figures that make up each tessellation.

7. 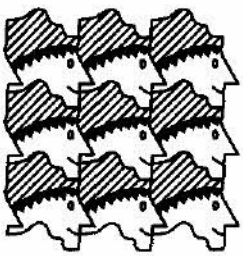

8. 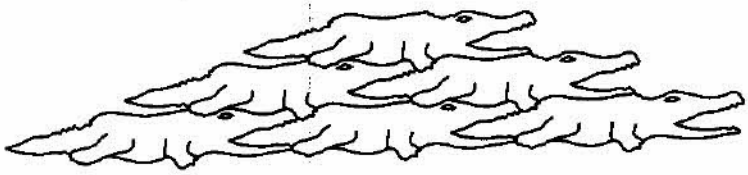

Use each figure to create a tessellation on dot paper.

9. 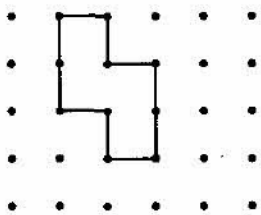

10. 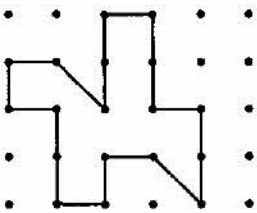

11. 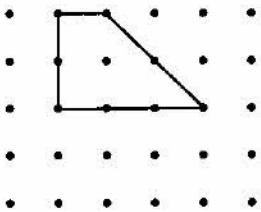

Determine whether each figure will tessellate a plane.

12. rhombus
13. acute triangle
14. regular decagon
15. regular hexagon
16. regular dodecagon
17. regular 15-gon

© Pearson Education, Inc., publishing as Pearson Prentice Hall. All rights reserved.